Name _____

No work adding

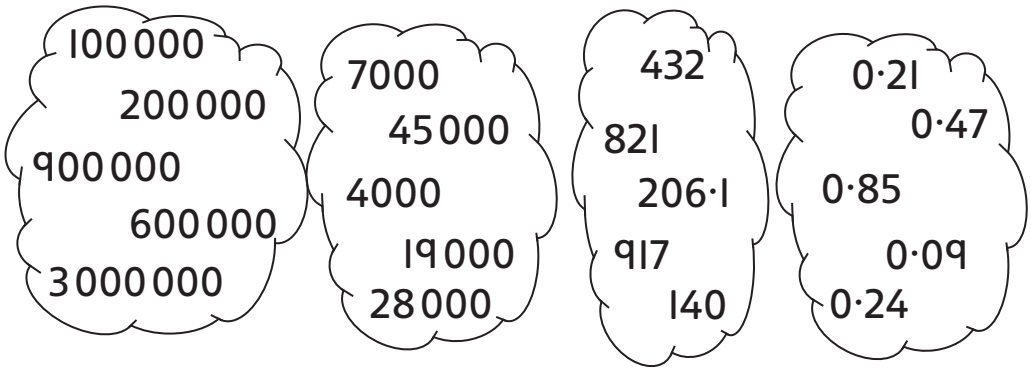

Choose a number from each cloud to add together.
Write out the addition, solve it in your head and write the total.
Do this four times.

1 _____

2 _____

3 _____

4 _____

Addition challenge!

Use a written method to solve these additions. Show your working.

5 28·21 + 16·47 + 3·09 =

	2	8	·	2	1
	1	6	·	4	7
+		3	·	0	9

6 9·7 + 18·36 + 44·88 =

© abacus Resource Sheet © Pearson Education Ltd 2017

Name _____

Addition challenge!

7 7·94 + 80·69 + 53·45 =

8 16·15 + 31·82 + 27·72 =

Adding and checking

9 The top three games in a shop cost £35·89, £28·45 and £19·20. How much is it for all three games?

10 Use the inverse to check the answer to this addition.

6844·3 + 798·71 = 7743·01

11

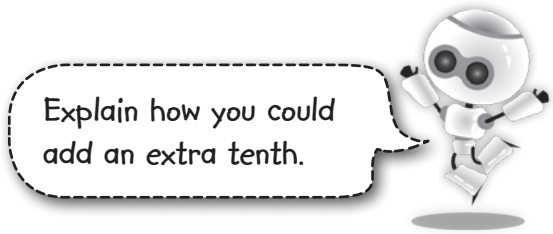

Write and solve your own addition. Check it using the inverse.

I found this:

Easy Challenging I needed help

© abacus Resource Sheet © Pearson Education Ltd 2017